Picture/Map Based Questions [5 Marks]

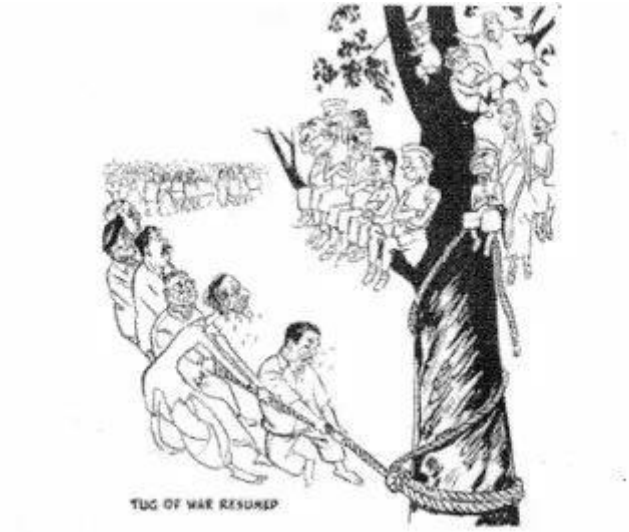

A. Study the picture given below and answer the questions that follow:

Questions

1. **What does the cartoon represent?**
2. **What does the term 'Tug of war' refer to?**
3. **Who has been shown on the branches of tree?**

Answer:

1. Cartoon represents dominance of Congress which is being tug by opposition parties to throw Congress out of power.
2. 'Tug of war' refer to pulling out the Congress by criticism and mentioning its weaknesses in an honest and justified manner.
3. Pt. Jawahar Lai Nehru alongwith his colleagues in the cabinet.

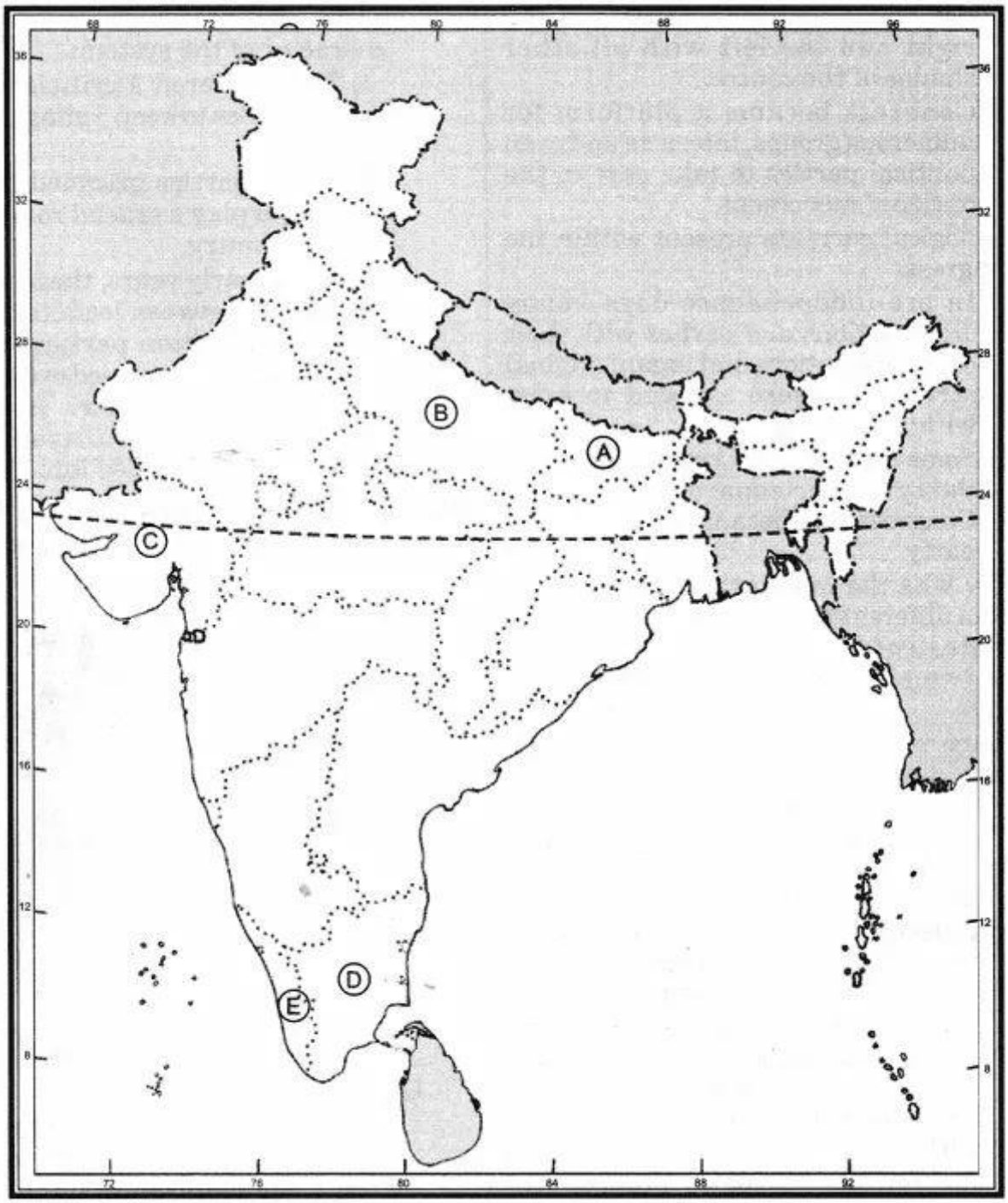

Bl. In the outline political map of India given below, five States have been marked as A, B, C, D and E. With the help of the information given below, identify them and write their correct names in your answer book along with the serial number of the information used and the related alphabet in the map.

Material Downloaded from SUPERCOP

Questions

(i) The State to which C. Rajagopalachari, the first Indian Governor-General of India, belonged.

(ii) The State where the first non-Congress Government was formed by E.M.S. Namboodiripad.

(iii) The State to which Rafi Ahmed Kidwai, the Union Minister for Food and Agriculture (1952-54) belonged.

(iv) The State which faced the most acute food crisis in 1965-1967.

(v) The State which led the country to White Revolution through Dairy Cooperative Movement.

Answer:

A — (iv) Bihar B — (iii) Uttar Pradesh C — (v) Gujarat D — (i) Tamil Nadu C — (a) Kerala

2.

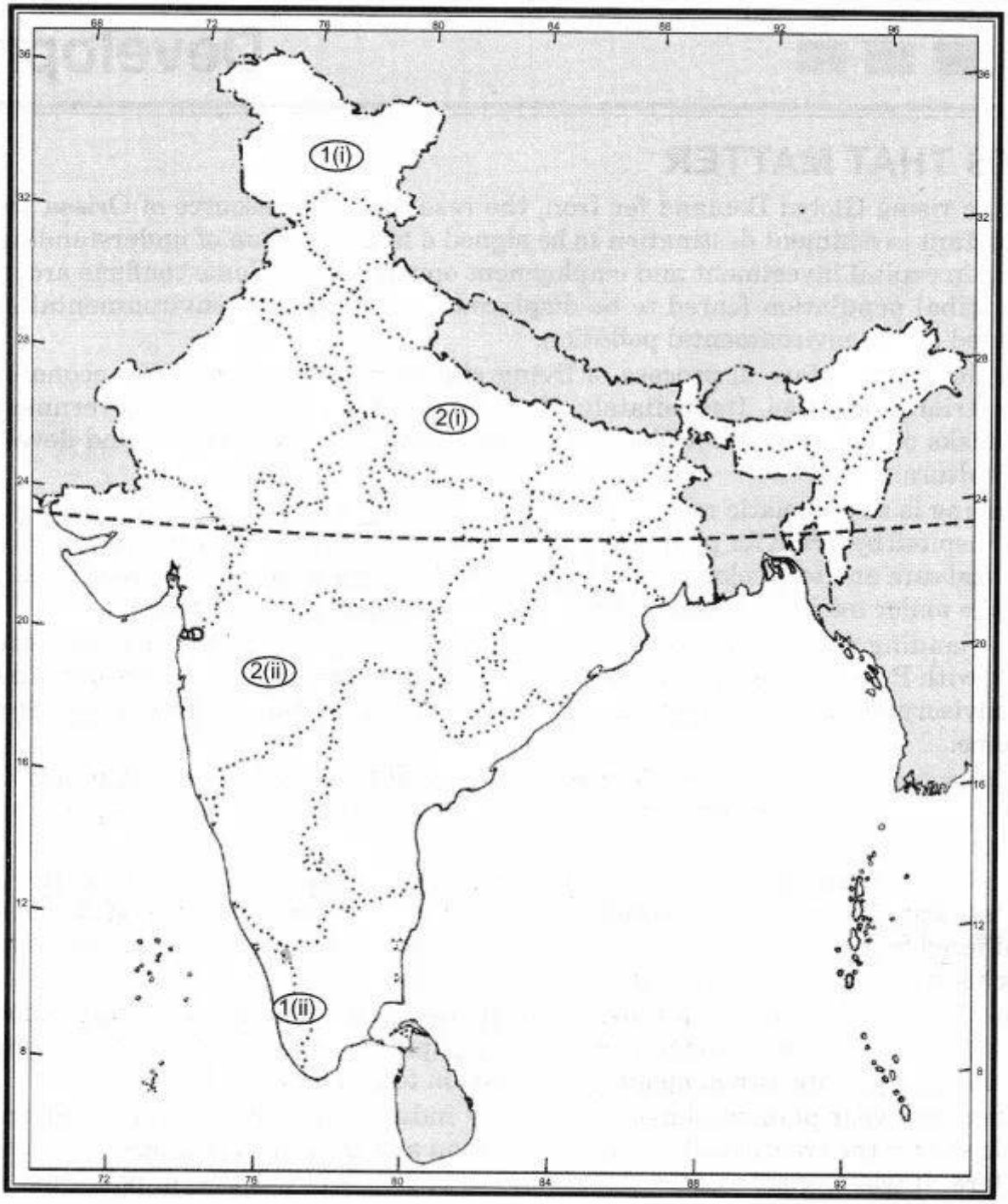

On a political outline map of India locate and label the following and symbolise them as indicated:

Material Downloaded from SUPERCOP

Questions

1. **Two states where Congress was not in power at some point during 1952-67.**
2. **Two states where the Congress remained in power through this period.**

Answer:

1. (i) Jammu & Kashmir (ii) Kerala
2. (i) Uttar Pradesh (ii) Maharashtra

Material Downloaded from SUPERCOP